التقويم التشخيصي

شتنبر 2019

المستوى الأول

الرياضيات

$$\begin{array}{r} 1 \\ 28 \\ +45 \\ \hline 73 \end{array}$$

اسمي:.....

1)

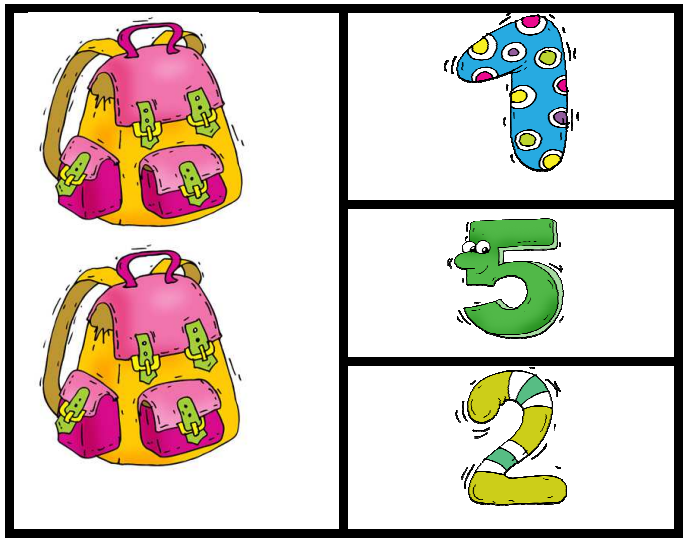

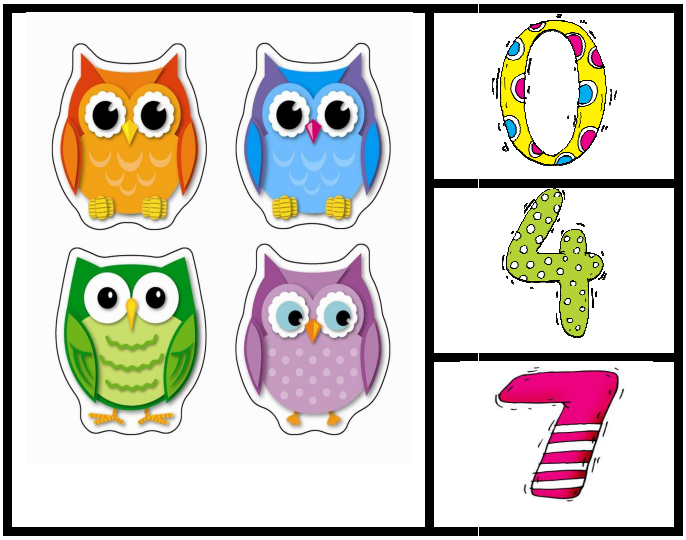

أحيط العدد المناسب:

2)أرسم عدد الكرات المطلوب:

8

6

3)

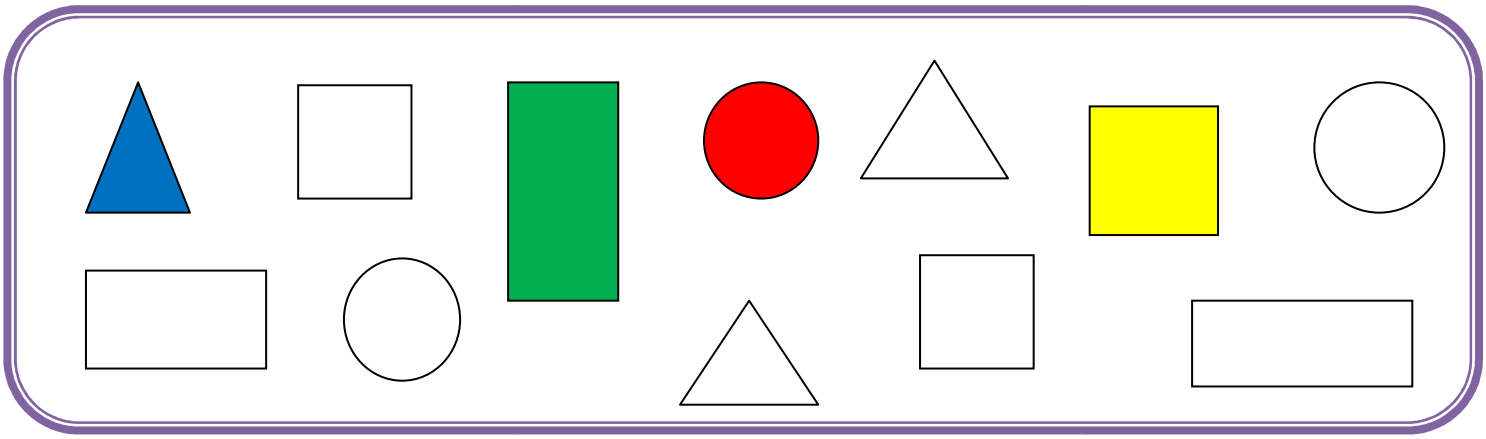

ألون حسب المطلوب:

4)

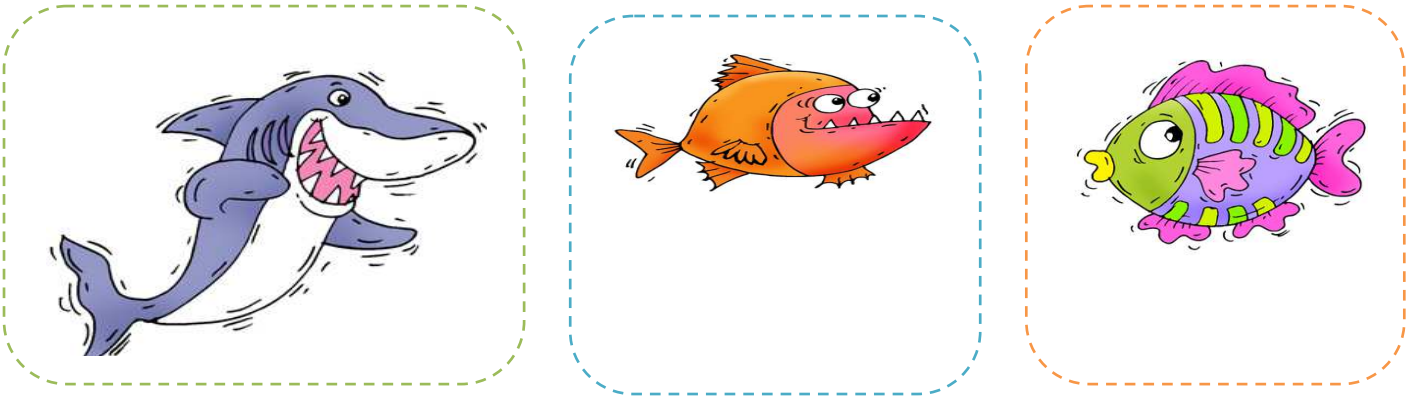

أحيط بخط أكبرسمكة:

5)

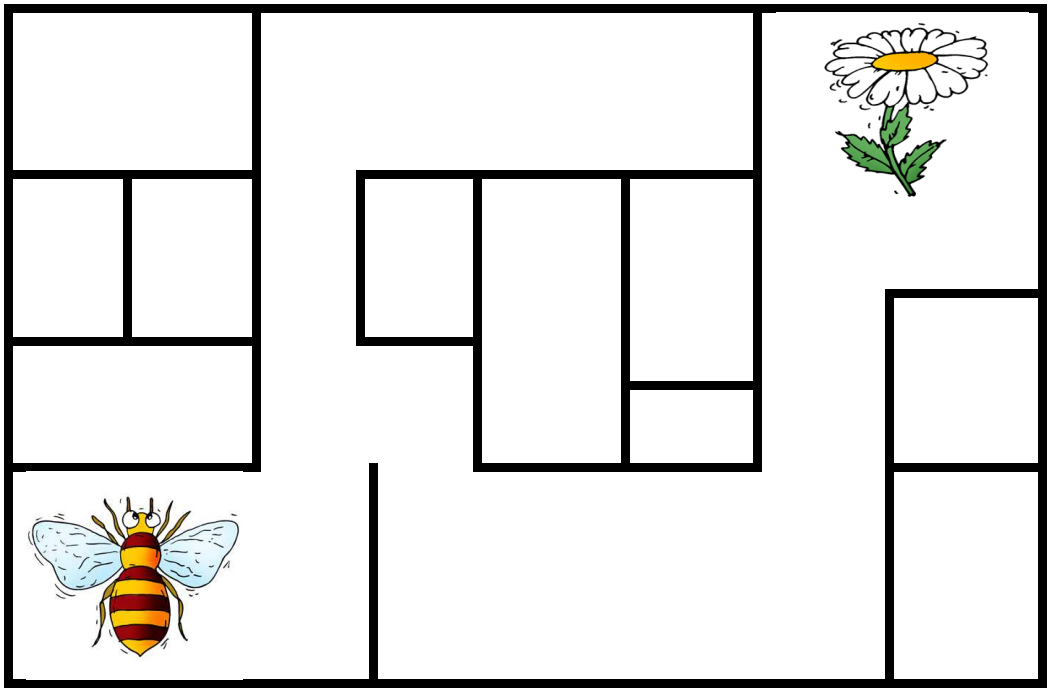

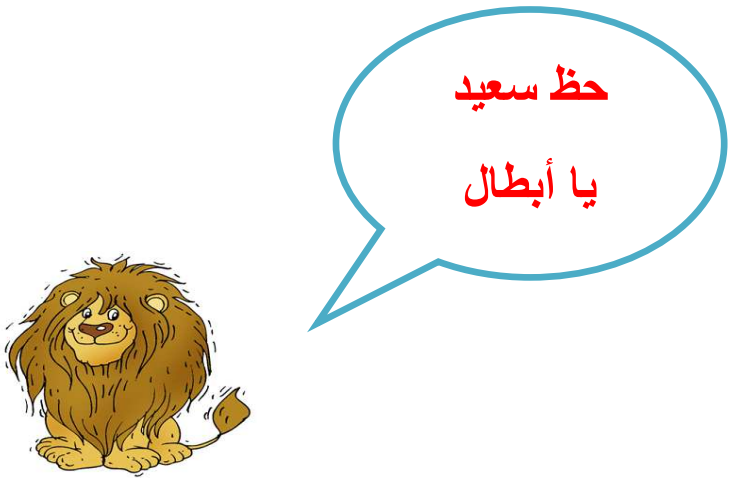

ساعد نحول لكي يصل الى الزهرة: